Cambridge International Examinations
Cambridge International General Certificate of Secondary Education

GEOGRAPHY **0460/43**

Paper 4 Alternative to Coursework **May/June 2014**

INSERT

1 hour 30 minutes

READ THESE INSTRUCTIONS FIRST

This Insert contains Photograph A, Figs 1, 2 and 3 and Tables 1 and 2 for Question 1, and Tables 3 and 4 for Question 2.

The Insert is **not** required by the Examiner.

The syllabus is approved for use in England, Wales and Northern Ireland as a Cambridge International Level 1/Level 2 Certificate.

This document consists of **7** printed pages and **1** blank page.

DC (CW/SW) 80101/5
© UCLES 2014

https://xtremepape.rs/

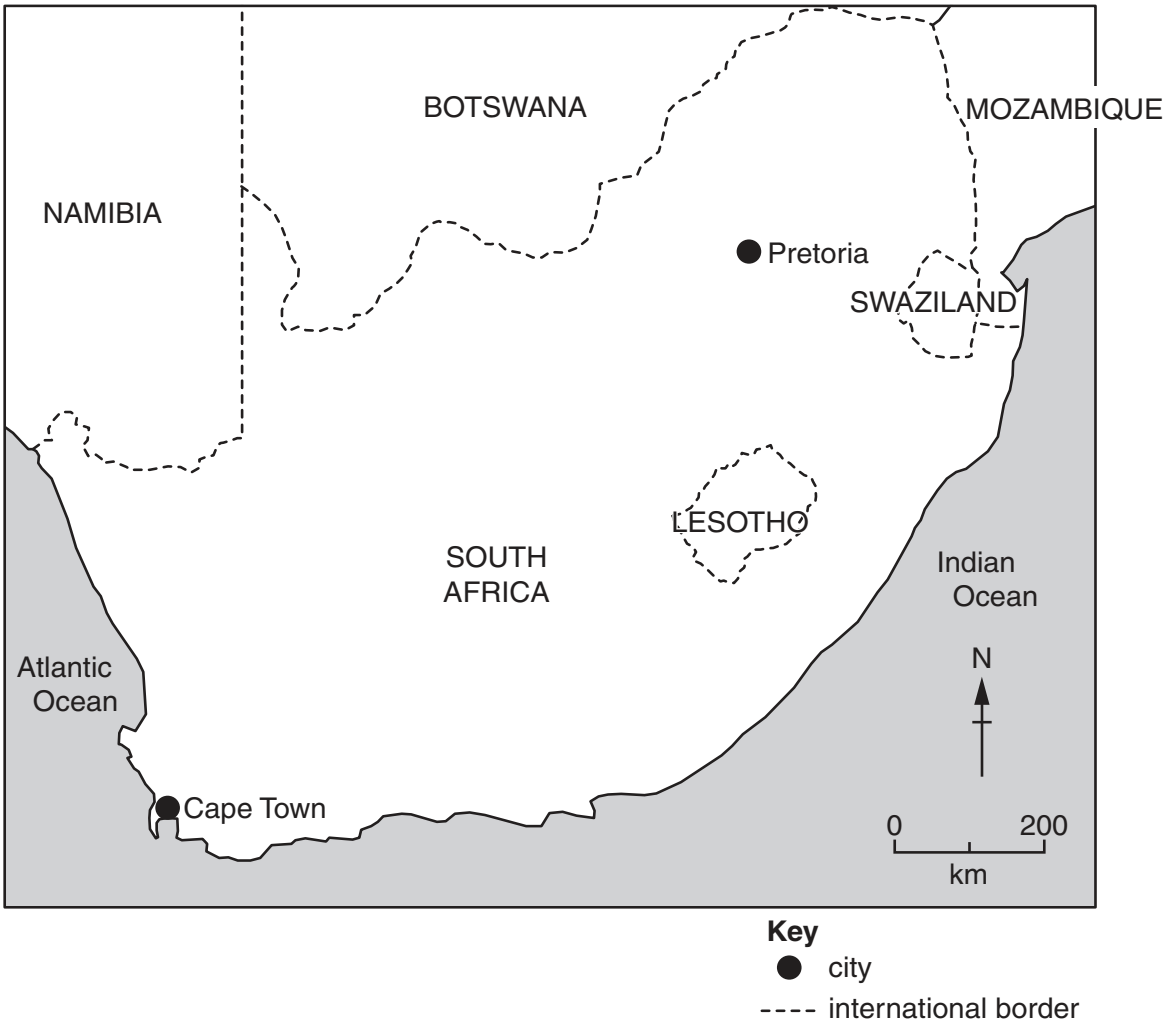

Fig. 1 for Question 1

Location of Pretoria and Cape Town

https://xtremepape.rs/

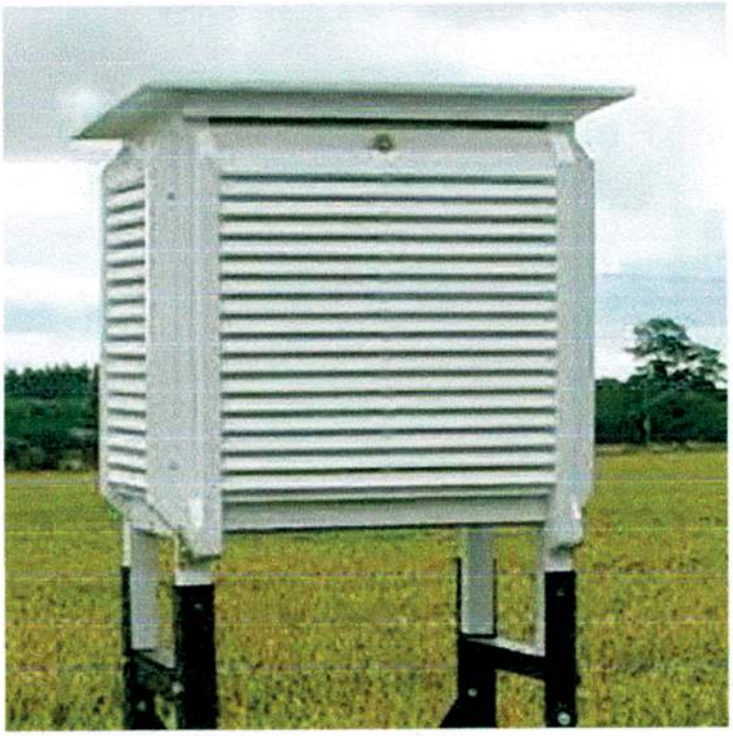

Photograph A for Question 1

https://xtremepape.rs/

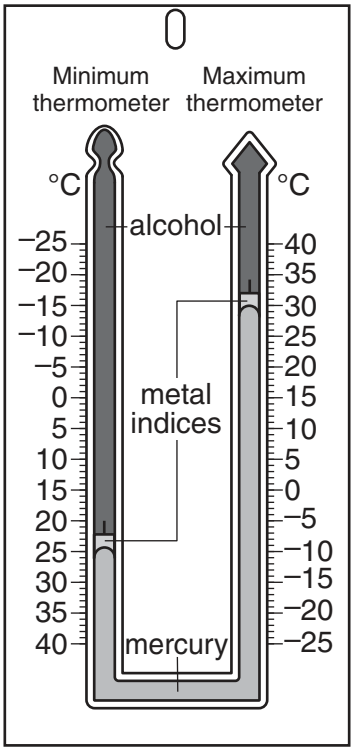

Fig. 2 for Question 1

Maximum-Minimum thermometer

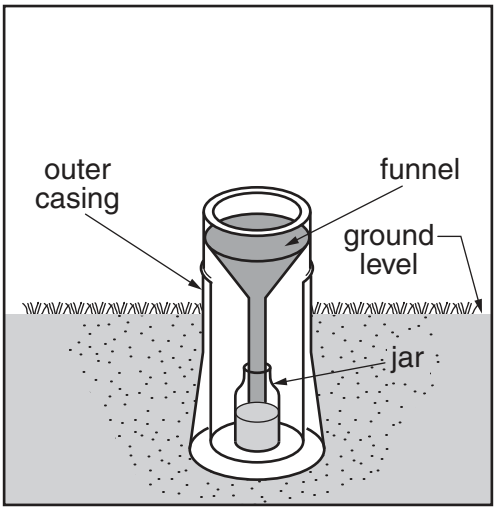

Fig. 3 for Question 1

Rain gauge

https://xtremepape.rs/

Table 1 for Question 1

Daily temperatures in July for Pretoria and Cape Town

Pretoria			Cape Town		
Date in July	Maximum temp °C	Minimum temp °C	Date in July	Maximum temp °C	Minimum temp °C
1	15.5	0.8	1	15.9	3.7
2	15.6	3.2	2	15.8	5.2
3	15.2	5.2	3	18.8	4.1
4	16.1	2.1	4	16.9	8.8
5	16.7	3.6	5	15.8	9.0
6	17.6	2.3	6	16.1	6.0
7	18.8	7.3	7	16.7	6.1
8	11.7	1.6	8	16.4	8.0
9	14.8	–2.8	9	16.0	11.7
10	15.9	0.8	10	16.1	7.6
11	17.4	0.7	11	16.7	6.0
12	18.0	5.1	12	17.6	6.3
13	18.7	7.8	13	17.2	6.2
14	11.6	2.1	14	13.5	12.2
15	10.0	–1.4	15	14.4	5.4
16	13.0	–4.7	16	13.5	5.3
17	11.5	1.8	17	15.8	2.8
18	8.9	1.5	18	18.3	2.1
19	13.5	–1.9	19	19.0	4.6
20	16.2	2.5	20	22.2	3.6
21	20.3	2.5	21	24.6	5.4
22	22.0	6.7	22	19.0	9.3
23	16.5	3.3	23	15.4	10.3
24	19.7	–2.0	24	15.7	11.6
25	22.1	7.8	25	16.4	11.5
26	23.2	6.2	26	15.8	10.1
27	24.0	11.0	27	15.4	11.6
28	22.2	8.2	28	15.7	9.3
29	17.5	0.5	29	16.2	10.8
30	19.0	**4.0**	30	13.1	7.4
31	19.5	**7.5**	31	19.5	8.5

https://xtremepape.rs/

Table 2 for Question 1

Temperature and rainfall data in July for Cape Town

Date in July	Maximum temperature (°C)	Rainfall (mm)
1	15.9	0
2	15.8	0
3	18.8	0
4	16.9	0
5	15.8	1
6	16.1	0
7	16.7	3
8	16.4	13
9	16.0	1
10	16.1	2
11	16.7	0
12	17.6	0
13	17.2	2
14	13.5	12
15	14.4	7
16	13.5	1
17	15.8	0
18	18.3	0
19	19.0	0
20	22.2	0
21	24.6	0
22	19.0	3
23	15.4	20
24	15.7	3
25	16.4	1
26	15.8	9
27	15.4	2
28	15.7	**15**
29	16.2	**4**
30	13.1	2
31	19.5	0

© UCLES 2014

https://xtremepape.rs/

Table 3 for Question 2

Average number of storeys at selected points

		Distance away from centre of CBD			
Transect	CBD	1 km	2 km	3 km	4 km
North	7.5	**2.7**	1.5	1.2	1.0
East	10.3	1.7	5.9	1.5	0
South	6.3	2.5	1.5	1.2	1.8
West	8.2	2.3	**2.0**	1.3	1.0

Table 4

Land use percentages for the CBD and four transects

Land use		Transect			
	CBD	North	East	South	West
Residential	2	72	33	49	85
Commercial	63	7	34	24	5
Offices	25	9	9	7	0
Services	10	0	24	2	0
Industry	0	12	0	18	10

© UCLES 2014

https://xtremepape.rs/

BLANK PAGE

Permission to reproduce items where third-party owned material protected by copyright is included has been sought and cleared where possible. Every reasonable effort has been made by the publisher (UCLES) to trace copyright holders, but if any items requiring clearance have unwittingly been included, the publisher will be pleased to make amends at the earliest possible opportunity.

Cambridge International Examinations is part of the Cambridge Assessment Group. Cambridge Assessment is the brand name of University of Cambridge Local Examinations Syndicate (UCLES), which is itself a department of the University of Cambridge.

© UCLES 2014

https://xtremepape.rs/